Word Addition and Subtraction (within 10)

Name:

Solve each problem.

1) Olivia had four pieces of candy. Her friend gave her three more pieces. How many pieces of candy did Olivia have total?

2) A grocery store had seven bottles of regular soda and three bottles of diet soda. How many bottles did they have total?

3) At the arcade Roger had won seven tickets. Later he won three more tickets. How many tickets did Roger have total?

4) Tiffany had two books. If she bought two more at a yard sale how many would she have total?

5) Victor was playing basketball with his friend. Victor scored four points and his friend scored four points. How many points did they score total?

6) A farmer planted five seeds on Wednesday and another four seeds on Thursday. How many seeds did he plant total?

7) A fast food restaurant sold eight small hotdogs and two large hotdogs. How many hotdogs did they sell total?

8) A store sold four cold drinks and two hot drinks. How many drinks did they sell total?

9) Edward had five books. During the book fair he bought three more. How many books did Edward have total?

10) George had $5. Later he sold some of his old toys and got another $4. How much money does he have total?

11) A clown gave away six balloons to girls and four balloons to boys. How many balloons did he give away total?

12) A baker already had five cakes but made two extra. How many cakes did the baker have total?

Answers

1. _____
2. _____
3. _____
4. _____
5. _____
6. _____
7. _____
8. _____
9. _____
10. _____
11. _____
12. _____

1-10	92	83	75	67	58	50	42	33	25	17
11-12	8	0								

Word Addition and Subtraction (within 10) Name: **Answer Key**

Solve each problem.

1) Olivia had four pieces of candy. Her friend gave her three more pieces. How many pieces of candy did Olivia have total? Add To (Result Unknown)

2) A grocery store had seven bottles of regular soda and three bottles of diet soda. How many bottles did they have total? Add To (Result Unknown)

3) At the arcade Roger had won seven tickets. Later he won three more tickets. How many tickets did Roger have total? Add To (Result Unknown)

4) Tiffany had two books. If she bought two more at a yard sale how many would she have total? Add To (Result Unknown)

5) Victor was playing basketball with his friend. Victor scored four points and his friend scored four points. How many points did they score total? Add To (Result Unknown)

6) A farmer planted five seeds on Wednesday and another four seeds on Thursday. How many seeds did he plant total? Add To (Result Unknown)

7) A fast food restaurant sold eight small hotdogs and two large hotdogs. How many hotdogs did they sell total? Add To (Result Unknown)

8) A store sold four cold drinks and two hot drinks. How many drinks did they sell total? Add To (Result Unknown)

9) Edward had five books. During the book fair he bought three more. How many books did Edward have total? Add To (Result Unknown)

10) George had $5. Later he sold some of his old toys and got another $4. How much money does he have total? Add To (Result Unknown)

11) A clown gave away six balloons to girls and four balloons to boys. How many balloons did he give away total? Add To (Result Unknown)

12) A baker already had five cakes but made two extra. How many cakes did the baker have total? Add To (Result Unknown)

Answers

1. 7
2. 10
3. 10
4. 4
5. 8
6. 9
7. 10
8. 6
9. 8
10. 9
11. 10
12. 7

1-10	92	83	75	67	58	50	42	33	25	17
11-12	8	0								

Word Addition and Subtraction (within 10)

Name:

Solve each problem.

9	7	10	8	10
8	10	6	9	4

1) Olivia had four pieces of candy. Her friend gave her three more pieces. How many pieces of candy did Olivia have total?

2) A grocery store had seven bottles of regular soda and three bottles of diet soda. How many bottles did they have total?

3) At the arcade Roger had won seven tickets. Later he won three more tickets. How many tickets did Roger have total?

4) Tiffany had two books. If she bought two more at a yard sale how many would she have total?

5) Victor was playing basketball with his friend. Victor scored four points and his friend scored four points. How many points did they score total?

6) A farmer planted five seeds on Wednesday and another four seeds on Thursday. How many seeds did he plant total?

7) A fast food restaurant sold eight small hotdogs and two large hotdogs. How many hotdogs did they sell total?

8) A store sold four cold drinks and two hot drinks. How many drinks did they sell total?

9) Edward had five books. During the book fair he bought three more. How many books did Edward have total?

10) George had $5. Later he sold some of his old toys and got another $4. How much money does he have total?

Answers

1. _____
2. _____
3. _____
4. _____
5. _____
6. _____
7. _____
8. _____
9. _____
10. _____

1-10	90	80	70	60	50	40	30	20	10	0

Word Addition and Subtraction (within 10)

Name:

Solve each problem.

1) For a party Henry spent five dollars on food and three dollars on drinks. How much did Henry spend total?

2) A store has five shirts. Later they got in four more shirts. How many shirts does the store have now?

3) Emily spent three minutes drawing at school and two minutes drawing at home. How many minutes total did she spend drawing?

4) Billy owned eight baseball cards. For his birthday he got two more. How many cards does Billy have total?

5) A fast food restaurant sold five small hotdogs and five large hotdogs. How many hotdogs did they sell total?

6) A baker already had three cakes but made two extra. How many cakes did the baker have total?

7) A restaurant sold six sodas in the morning and two in the afternoon. How many sodas did they sell total?

8) In the first half of a trivia game Dave scored seven points. In the second half he scored two points. How many points did he score total?

9) Isabel had two books. If she bought eight more at a yard sale how many would she have total?

10) There were four people in line at lunch when two more got in line. How many people were there total in line?

11) For Halloween Kaleb got six ounces of candy and Maria got two ounces of candy. What is the combined weight they received?

12) A pet store had seven kittens. If they got another three kittens, how many would they have total?

Answers

1. _____
2. _____
3. _____
4. _____
5. _____
6. _____
7. _____
8. _____
9. _____
10. _____
11. _____
12. _____

1-10	92	83	75	67	58	50	42	33	25	17
11-12	8	0								

Word Addition and Subtraction (within 10) Name: **Answer Key**

Solve each problem.

1) For a party Henry spent five dollars on food and three dollars on drinks. How much did Henry spend total? Add To (Result Unknown)

2) A store has five shirts. Later they got in four more shirts. How many shirts does the store have now? Add To (Result Unknown)

3) Emily spent three minutes drawing at school and two minutes drawing at home. How many minutes total did she spend drawing? Add To (Result Unknown)

4) Billy owned eight baseball cards. For his birthday he got two more. How many cards does Billy have total? Add To (Result Unknown)

5) A fast food restaurant sold five small hotdogs and five large hotdogs. How many hotdogs did they sell total? Add To (Result Unknown)

6) A baker already had three cakes but made two extra. How many cakes did the baker have total? Add To (Result Unknown)

7) A restaurant sold six sodas in the morning and two in the afternoon. How many sodas did they sell total? Add To (Result Unknown)

8) In the first half of a trivia game Dave scored seven points. In the second half he scored two points. How many points did he score total? Add To (Result Unknown)

9) Isabel had two books. If she bought eight more at a yard sale how many would she have total? Add To (Result Unknown)

10) There were four people in line at lunch when two more got in line. How many people were there total in line? Add To (Result Unknown)

11) For Halloween Kaleb got six ounces of candy and Maria got two ounces of candy. What is the combined weight they received? Add To (Result Unknown)

12) A pet store had seven kittens. If they got another three kittens, how many would they have total? Add To (Result Unknown)

Answers

1. 8
2. 9
3. 5
4. 10
5. 10
6. 5
7. 8
8. 9
9. 10
10. 6
11. 8
12. 10

1-10	92	83	75	67	58	50	42	33	25	17
11-12	8	0								

Word Addition and Subtraction (within 10)

Name:

Solve each problem.

8	5	10	9	8
10	6	5	9	10

1) For a party Henry spent five dollars on food and three dollars on drinks. How much did Henry spend total?

2) A store has five shirts. Later they got in four more shirts. How many shirts does the store have now?

3) Emily spent three minutes drawing at school and two minutes drawing at home. How many minutes total did she spend drawing?

4) Billy owned eight baseball cards. For his birthday he got two more. How many cards does Billy have total?

5) A fast food restaurant sold five small hotdogs and five large hotdogs. How many hotdogs did they sell total?

6) A baker already had three cakes but made two extra. How many cakes did the baker have total?

7) A restaurant sold six sodas in the morning and two in the afternoon. How many sodas did they sell total?

8) In the first half of a trivia game Dave scored seven points. In the second half he scored two points. How many points did he score total?

9) Isabel had two books. If she bought eight more at a yard sale how many would she have total?

10) There were four people in line at lunch when two more got in line. How many people were there total in line?

Answers

1. _____
2. _____
3. _____
4. _____
5. _____
6. _____
7. _____
8. _____
9. _____
10. _____

1-10	90	80	70	60	50	40	30	20	10	0

Word Addition and Subtraction (within 10)

Name:

Solve each problem.

1) A grocery store had four bottles of regular soda and three bottles of diet soda. How many bottles did they have total?

2) Olivia had two books. If she bought four more at a yard sale how many would she have total?

3) For Halloween Jerry got six ounces of candy and Isabel got three ounces of candy. What is the combined weight they received?

4) Luke collected eight cans to recycle on Monday and two more on Tuesday. How many cans did Luke collect all together?

5) A store sold three cold drinks and two hot drinks. How many drinks did they sell total?

6) For a party Henry spent six dollars on food and four dollars on drinks. How much did Henry spend total?

7) Mike had seven books. During the book fair he bought three more. How many books did Mike have total?

8) There were two people in line at lunch when two more got in line. How many people were there total in line?

9) A clown gave away five balloons to girls and five balloons to boys. How many balloons did he give away total?

10) Ned owned three baseball cards. For his birthday he got three more. How many cards does Ned have total?

11) At the arcade Roger had won seven tickets. Later he won two more tickets. How many tickets did Roger have total?

12) A store has six shirts. Later they got in three more shirts. How many shirts does the store have now?

Answers

1. _____
2. _____
3. _____
4. _____
5. _____
6. _____
7. _____
8. _____
9. _____
10. _____
11. _____
12. _____

1-10	92	83	75	67	58	50	42	33	25	17
11-12	8	0								

Word Addition and Subtraction (within 10) Name: **Answer Key**

Solve each problem.

1) A grocery store had four bottles of regular soda and three bottles of diet soda. How many bottles did they have total? Add To (Result Unknown)

2) Olivia had two books. If she bought four more at a yard sale how many would she have total? Add To (Result Unknown)

3) For Halloween Jerry got six ounces of candy and Isabel got three ounces of candy. What is the combined weight they received? Add To (Result Unknown)

4) Luke collected eight cans to recycle on Monday and two more on Tuesday. How many cans did Luke collect all together? Add To (Result Unknown)

5) A store sold three cold drinks and two hot drinks. How many drinks did they sell total? Add To (Result Unknown)

6) For a party Henry spent six dollars on food and four dollars on drinks. How much did Henry spend total? Add To (Result Unknown)

7) Mike had seven books. During the book fair he bought three more. How many books did Mike have total? Add To (Result Unknown)

8) There were two people in line at lunch when two more got in line. How many people were there total in line? Add To (Result Unknown)

9) A clown gave away five balloons to girls and five balloons to boys. How many balloons did he give away total? Add To (Result Unknown)

10) Ned owned three baseball cards. For his birthday he got three more. How many cards does Ned have total? Add To (Result Unknown)

11) At the arcade Roger had won seven tickets. Later he won two more tickets. How many tickets did Roger have total? Add To (Result Unknown)

12) A store has six shirts. Later they got in three more shirts. How many shirts does the store have now? Add To (Result Unknown)

Answers

1. 7
2. 6
3. 9
4. 10
5. 5
6. 10
7. 10
8. 4
9. 10
10. 6
11. 9
12. 9

1-10	92	83	75	67	58	50	42	33	25	17
11-12	8	0								

Word Addition and Subtraction (within 10)

Name:

Solve each problem.

10	10	10	5	10
7	6	6	9	4

1) A grocery store had four bottles of regular soda and three bottles of diet soda. How many bottles did they have total?

2) Olivia had two books. If she bought four more at a yard sale how many would she have total?

3) For Halloween Jerry got six ounces of candy and Isabel got three ounces of candy. What is the combined weight they received?

4) Luke collected eight cans to recycle on Monday and two more on Tuesday. How many cans did Luke collect all together?

5) A store sold three cold drinks and two hot drinks. How many drinks did they sell total?

6) For a party Henry spent six dollars on food and four dollars on drinks. How much did Henry spend total?

7) Mike had seven books. During the book fair he bought three more. How many books did Mike have total?

8) There were two people in line at lunch when two more got in line. How many people were there total in line?

9) A clown gave away five balloons to girls and five balloons to boys. How many balloons did he give away total?

10) Ned owned three baseball cards. For his birthday he got three more. How many cards does Ned have total?

Answers

1. _____
2. _____
3. _____
4. _____
5. _____
6. _____
7. _____
8. _____
9. _____
10. _____

1-10	90	80	70	60	50	40	30	20	10	0

Word Addition and Subtraction (within 10)

Name:

Solve each problem.

1) A farmer planted eight seeds on Wednesday and another two seeds on Thursday. How many seeds did he plant total?

2) A restaurant sold four sodas in the morning and three in the afternoon. How many sodas did they sell total?

3) Jerry was playing basketball with his friend. Jerry scored six points and his friend scored two points. How many points did they score total?

4) Janet picked up seven pieces of paper from the floor. If Dave picked up three pieces, how many did they pick up total?

5) For Halloween Cody got five ounces of candy and Sarah got two ounces of candy. What is the combined weight they received?

6) While exercising Edward did six push-ups in the morning and three more in the afternoon. How many push-ups did Edward do total?

7) A fast food restaurant sold five small hotdogs and two large hotdogs. How many hotdogs did they sell total?

8) For a party Mike spent six dollars on food and four dollars on drinks. How much did Mike spend total?

9) Paul had five books. During the book fair he bought three more. How many books did Paul have total?

10) While playing a game Billy had seven points. If he scored another two points, how many points would he have total?

11) On Facebook Katie had five photos of her friends and five photos of her family. How many photos did she have total?

12) At the fair Faye started with four tickets and then bought two more. How many tickets did Faye have total?

Answers

1. _____
2. _____
3. _____
4. _____
5. _____
6. _____
7. _____
8. _____
9. _____
10. _____
11. _____
12. _____

1-10	92	83	75	67	58	50	42	33	25	17
11-12	8	0								

Word Addition and Subtraction (within 10) Name: **Answer Key**

Solve each problem.

1) A farmer planted eight seeds on Wednesday and another two seeds on Thursday. How many seeds did he plant total? Add To (Result Unknown)

2) A restaurant sold four sodas in the morning and three in the afternoon. How many sodas did they sell total? Add To (Result Unknown)

3) Jerry was playing basketball with his friend. Jerry scored six points and his friend scored two points. How many points did they score total? Add To (Result Unknown)

4) Janet picked up seven pieces of paper from the floor. If Dave picked up three pieces, how many did they pick up total? Add To (Result Unknown)

5) For Halloween Cody got five ounces of candy and Sarah got two ounces of candy. What is the combined weight they received? Add To (Result Unknown)

6) While exercising Edward did six push-ups in the morning and three more in the afternoon. How many push-ups did Edward do total? Add To (Result Unknown)

7) A fast food restaurant sold five small hotdogs and two large hotdogs. How many hotdogs did they sell total? Add To (Result Unknown)

8) For a party Mike spent six dollars on food and four dollars on drinks. How much did Mike spend total? Add To (Result Unknown)

9) Paul had five books. During the book fair he bought three more. How many books did Paul have total? Add To (Result Unknown)

10) While playing a game Billy had seven points. If he scored another two points, how many points would he have total? Add To (Result Unknown)

11) On Facebook Katie had five photos of her friends and five photos of her family. How many photos did she have total? Add To (Result Unknown)

12) At the fair Faye started with four tickets and then bought two more. How many tickets did Faye have total? Add To (Result Unknown)

Answers

1. 10
2. 7
3. 8
4. 10
5. 7
6. 9
7. 7
8. 10
9. 8
10. 9
11. 10
12. 6

1-10	92	83	75	67	58	50	42	33	25	17
11-12	8	0								

Word Addition and Subtraction (within 10)

Name:

Solve each problem.

7	10	9	8	7
8	7	9	10	10

1) A farmer planted eight seeds on Wednesday and another two seeds on Thursday. How many seeds did he plant total?

2) A restaurant sold four sodas in the morning and three in the afternoon. How many sodas did they sell total?

3) Jerry was playing basketball with his friend. Jerry scored six points and his friend scored two points. How many points did they score total?

4) Janet picked up seven pieces of paper from the floor. If Dave picked up three pieces, how many did they pick up total?

5) For Halloween Cody got five ounces of candy and Sarah got two ounces of candy. What is the combined weight they received?

6) While exercising Edward did six push-ups in the morning and three more in the afternoon. How many push-ups did Edward do total?

7) A fast food restaurant sold five small hotdogs and two large hotdogs. How many hotdogs did they sell total?

8) For a party Mike spent six dollars on food and four dollars on drinks. How much did Mike spend total?

9) Paul had five books. During the book fair he bought three more. How many books did Paul have total?

10) While playing a game Billy had seven points. If he scored another two points, how many points would he have total?

Answers

1. _____
2. _____
3. _____
4. _____
5. _____
6. _____
7. _____
8. _____
9. _____
10. _____

1-10	90	80	70	60	50	40	30	20	10	0

Word Addition and Subtraction (within 10)

Name:

Solve each problem.

1) While exercising Adam did eight push-ups in the morning and two more in the afternoon. How many push-ups did Adam do total?

2) A store sold seven cold drinks and two hot drinks. How many drinks did they sell total?

3) For Halloween Ned got five ounces of candy and Vanessa got three ounces of candy. What is the combined weight they received?

4) Maria had six sheets of paper in her desk and two more in her backpack. How many did she have total?

5) At the zoo Isabel took six pictures. If her sister took another four pictures, how many did they take total?

6) Robin had five DS games and his friend had four games. How many do they have total?

7) Mike collected four cans to recycle on Monday and two more on Tuesday. How many cans did Mike collect all together?

8) While playing a game Henry had seven points. If he scored another three points, how many points would he have total?

9) A baker already had six cakes but made four extra. How many cakes did the baker have total?

10) For a party Cody spent four dollars on food and three dollars on drinks. How much did Cody spend total?

11) In the first half of a trivia game Dave scored three points. In the second half he scored two points. How many points did he score total?

12) A store has five shirts. Later they got in two more shirts. How many shirts does the store have now?

Answers

1. _____
2. _____
3. _____
4. _____
5. _____
6. _____
7. _____
8. _____
9. _____
10. _____
11. _____
12. _____

1-10	92	83	75	67	58	50	42	33	25	17
11-12	8	0								

Word Addition and Subtraction (within 10) Name: **Answer Key**

Solve each problem.

1) While exercising Adam did eight push-ups in the morning and two more in the afternoon. How many push-ups did Adam do total? Add To (Result Unknown)

2) A store sold seven cold drinks and two hot drinks. How many drinks did they sell total? Add To (Result Unknown)

3) For Halloween Ned got five ounces of candy and Vanessa got three ounces of candy. What is the combined weight they received? Add To (Result Unknown)

4) Maria had six sheets of paper in her desk and two more in her backpack. How many did she have total? Add To (Result Unknown)

5) At the zoo Isabel took six pictures. If her sister took another four pictures, how many did they take total? Add To (Result Unknown)

6) Robin had five DS games and his friend had four games. How many do they have total? Add To (Result Unknown)

7) Mike collected four cans to recycle on Monday and two more on Tuesday. How many cans did Mike collect all together? Add To (Result Unknown)

8) While playing a game Henry had seven points. If he scored another three points, how many points would he have total? Add To (Result Unknown)

9) A baker already had six cakes but made four extra. How many cakes did the baker have total? Add To (Result Unknown)

10) For a party Cody spent four dollars on food and three dollars on drinks. How much did Cody spend total? Add To (Result Unknown)

11) In the first half of a trivia game Dave scored three points. In the second half he scored two points. How many points did he score total? Add To (Result Unknown)

12) A store has five shirts. Later they got in two more shirts. How many shirts does the store have now? Add To (Result Unknown)

Answers

1. **10**
2. **9**
3. **8**
4. **8**
5. **10**
6. **9**
7. **6**
8. **10**
9. **10**
10. **7**
11. **5**
12. **7**

1-10	92	83	75	67	58	50	42	33	25	17
11-12	8	0								

Word Addition and Subtraction (within 10)

Name:

Solve each problem.

10	9	8	10	6
10	10	9	7	8

1) While exercising Adam did eight push-ups in the morning and two more in the afternoon. How many push-ups did Adam do total?

2) A store sold seven cold drinks and two hot drinks. How many drinks did they sell total?

3) For Halloween Ned got five ounces of candy and Vanessa got three ounces of candy. What is the combined weight they received?

4) Maria had six sheets of paper in her desk and two more in her backpack. How many did she have total?

5) At the zoo Isabel took six pictures. If her sister took another four pictures, how many did they take total?

6) Robin had five DS games and his friend had four games. How many do they have total?

7) Mike collected four cans to recycle on Monday and two more on Tuesday. How many cans did Mike collect all together?

8) While playing a game Henry had seven points. If he scored another three points, how many points would he have total?

9) A baker already had six cakes but made four extra. How many cakes did the baker have total?

10) For a party Cody spent four dollars on food and three dollars on drinks. How much did Cody spend total?

Answers

1. _____
2. _____
3. _____
4. _____
5. _____
6. _____
7. _____
8. _____
9. _____
10. _____

1-10	90	80	70	60	50	40	30	20	10	0

Word Addition and Subtraction (within 10)

Name:

Solve each problem.

1) Vanessa picked up seven pieces of paper from the floor. If Dave picked up two pieces, how many did they pick up total?

2) A store sold six cold drinks and four hot drinks. How many drinks did they sell total?

3) A fast food restaurant sold six small hotdogs and two large hotdogs. How many hotdogs did they sell total?

4) Sarah had five DS games and his friend had five games. How many do they have total?

5) Amy received eight text messages before noon and another two after noon. How many text messages did Amy receive total?

6) Bianca spent eight minutes drawing at school and two minutes drawing at home. How many minutes total did she spend drawing?

7) At the fair Olivia started with five tickets and then bought four more. How many tickets did Olivia have total?

8) An aquarium had six fish in it. Later they added four fish. How many fish are in the aquarium now?

9) A farmer planted six seeds on Wednesday and another three seeds on Thursday. How many seeds did he plant total?

10) A grocery store had four bottles of regular soda and three bottles of diet soda. How many bottles did they have total?

11) At the arcade Sam had won three tickets. Later he won three more tickets. How many tickets did Sam have total?

12) A clown gave away seven balloons to girls and three balloons to boys. How many balloons did he give away total?

Answers

1. _____
2. _____
3. _____
4. _____
5. _____
6. _____
7. _____
8. _____
9. _____
10. _____
11. _____
12. _____

1-10	92	83	75	67	58	50	42	33	25	17
11-12	8	0								

Word Addition and Subtraction (within 10) Name: **Answer Key**

Solve each problem.

1) Vanessa picked up seven pieces of paper from the floor. If Dave picked up two pieces, how many did they pick up total? Add To (Result Unknown)

2) A store sold six cold drinks and four hot drinks. How many drinks did they sell total? Add To (Result Unknown)

3) A fast food restaurant sold six small hotdogs and two large hotdogs. How many hotdogs did they sell total? Add To (Result Unknown)

4) Sarah had five DS games and his friend had five games. How many do they have total? Add To (Result Unknown)

5) Amy received eight text messages before noon and another two after noon. How many text messages did Amy receive total? Add To (Result Unknown)

6) Bianca spent eight minutes drawing at school and two minutes drawing at home. How many minutes total did she spend drawing? Add To (Result Unknown)

7) At the fair Olivia started with five tickets and then bought four more. How many tickets did Olivia have total? Add To (Result Unknown)

8) An aquarium had six fish in it. Later they added four fish. How many fish are in the aquarium now? Add To (Result Unknown)

9) A farmer planted six seeds on Wednesday and another three seeds on Thursday. How many seeds did he plant total? Add To (Result Unknown)

10) A grocery store had four bottles of regular soda and three bottles of diet soda. How many bottles did they have total? Add To (Result Unknown)

11) At the arcade Sam had won three tickets. Later he won three more tickets. How many tickets did Sam have total? Add To (Result Unknown)

12) A clown gave away seven balloons to girls and three balloons to boys. How many balloons did he give away total? Add To (Result Unknown)

Answers

1. 9
2. 10
3. 8
4. 10
5. 10
6. 10
7. 9
8. 10
9. 9
10. 7
11. 6
12. 10

1-10	92	83	75	67	58	50	42	33	25	17
11-12	8	0								

Word Addition and Subtraction (within 10)

Name:

Solve each problem.

7	10	10	10	9
9	9	10	10	8

1) Vanessa picked up seven pieces of paper from the floor. If Dave picked up two pieces, how many did they pick up total?

2) A store sold six cold drinks and four hot drinks. How many drinks did they sell total?

3) A fast food restaurant sold six small hotdogs and two large hotdogs. How many hotdogs did they sell total?

4) Sarah had five DS games and his friend had five games. How many do they have total?

5) Amy received eight text messages before noon and another two after noon. How many text messages did Amy receive total?

6) Bianca spent eight minutes drawing at school and two minutes drawing at home. How many minutes total did she spend drawing?

7) At the fair Olivia started with five tickets and then bought four more. How many tickets did Olivia have total?

8) An aquarium had six fish in it. Later they added four fish. How many fish are in the aquarium now?

9) A farmer planted six seeds on Wednesday and another three seeds on Thursday. How many seeds did he plant total?

10) A grocery store had four bottles of regular soda and three bottles of diet soda. How many bottles did they have total?

Answers

1. _____
2. _____
3. _____
4. _____
5. _____
6. _____
7. _____
8. _____
9. _____
10. _____

1-10	90	80	70	60	50	40	30	20	10	0

Word Addition and Subtraction (within 10)

Name:

Solve each problem.

1) Tom owned eight baseball cards. For his birthday he got two more. How many cards does Tom have total?

2) At the zoo Haley took three pictures. If her sister took another two pictures, how many did they take total?

3) Billy had $4. Later he sold some of his old toys and got another $4. How much money does he have total?

4) Edward had five dollars saved up. After doing some chores his mother gave him another four dollars. How much money does he have total?

5) A fast food restaurant sold five small hotdogs and two large hotdogs. How many hotdogs did they sell total?

6) On Facebook Emily had seven photos of her friends and three photos of her family. How many photos did she have total?

7) Sarah had six DS games and his friend had four games. How many do they have total?

8) While exercising Adam did seven push-ups in the morning and two more in the afternoon. How many push-ups did Adam do total?

9) For a party Will spent six dollars on food and four dollars on drinks. How much did Will spend total?

10) Katie picked up six pieces of paper from the floor. If Henry picked up two pieces, how many did they pick up total?

11) George had five books. During the book fair he bought three more. How many books did George have total?

12) At the arcade Ned had won three tickets. Later he won two more tickets. How many tickets did Ned have total?

Answers

1. _____
2. _____
3. _____
4. _____
5. _____
6. _____
7. _____
8. _____
9. _____
10. _____
11. _____
12. _____

1-10	92	83	75	67	58	50	42	33	25	17
11-12	8	0								

Word Addition and Subtraction (within 10) Name: **Answer Key**

Solve each problem.

1) Tom owned eight baseball cards. For his birthday he got two more. How many cards does Tom have total? Add To (Result Unknown)

2) At the zoo Haley took three pictures. If her sister took another two pictures, how many did they take total? Add To (Result Unknown)

3) Billy had $4. Later he sold some of his old toys and got another $4. How much money does he have total? Add To (Result Unknown)

4) Edward had five dollars saved up. After doing some chores his mother gave him another four dollars. How much money does he have total? Add To (Result Unknown)

5) A fast food restaurant sold five small hotdogs and two large hotdogs. How many hotdogs did they sell total? Add To (Result Unknown)

6) On Facebook Emily had seven photos of her friends and three photos of her family. How many photos did she have total? Add To (Result Unknown)

7) Sarah had six DS games and his friend had four games. How many do they have total? Add To (Result Unknown)

8) While exercising Adam did seven push-ups in the morning and two more in the afternoon. How many push-ups did Adam do total? Add To (Result Unknown)

9) For a party Will spent six dollars on food and four dollars on drinks. How much did Will spend total? Add To (Result Unknown)

10) Katie picked up six pieces of paper from the floor. If Henry picked up two pieces, how many did they pick up total? Add To (Result Unknown)

11) George had five books. During the book fair he bought three more. How many books did George have total? Add To (Result Unknown)

12) At the arcade Ned had won three tickets. Later he won two more tickets. How many tickets did Ned have total? Add To (Result Unknown)

Answers

1. 10
2. 5
3. 8
4. 9
5. 7
6. 10
7. 10
8. 9
9. 10
10. 8
11. 8
12. 5

1-10	92	83	75	67	58	50	42	33	25	17
11-12	8	0								

Word Addition and Subtraction (within 10)

Name:

Solve each problem.

9	10	10	5	8
7	10	8	10	9

1) Tom owned eight baseball cards. For his birthday he got two more. How many cards does Tom have total?

2) At the zoo Haley took three pictures. If her sister took another two pictures, how many did they take total?

3) Billy had $4. Later he sold some of his old toys and got another $4. How much money does he have total?

4) Edward had five dollars saved up. After doing some chores his mother gave him another four dollars. How much money does he have total?

5) A fast food restaurant sold five small hotdogs and two large hotdogs. How many hotdogs did they sell total?

6) On Facebook Emily had seven photos of her friends and three photos of her family. How many photos did she have total?

7) Sarah had six DS games and his friend had four games. How many do they have total?

8) While exercising Adam did seven push-ups in the morning and two more in the afternoon. How many push-ups did Adam do total?

9) For a party Will spent six dollars on food and four dollars on drinks. How much did Will spend total?

10) Katie picked up six pieces of paper from the floor. If Henry picked up two pieces, how many did they pick up total?

Answers

1. _____
2. _____
3. _____
4. _____
5. _____
6. _____
7. _____
8. _____
9. _____
10. _____

1-10	90	80	70	60	50	40	30	20	10	0

Word Addition and Subtraction (within 10)

Name:

Solve each problem.

1) A grocery store had five bottles of regular soda and two bottles of diet soda. How many bottles did they have total?

2) At the zoo Haley took six pictures. If her sister took another two pictures, how many did they take total?

3) Maria received seven text messages before noon and another three after noon. How many text messages did Maria receive total?

4) Amy had five pieces of candy. Her friend gave her three more pieces. How many pieces of candy did Amy have total?

5) At the fair Olivia started with eight tickets and then bought two more. How many tickets did Olivia have total?

6) An aquarium had seven fish in it. Later they added three fish. How many fish are in the aquarium now?

7) On Facebook Katie had three photos of her friends and two photos of her family. How many photos did she have total?

8) Sarah had five DS games and his friend had three games. How many do they have total?

9) A clown gave away seven balloons to girls and two balloons to boys. How many balloons did he give away total?

10) A farmer planted four seeds on Wednesday and another two seeds on Thursday. How many seeds did he plant total?

11) Vanessa picked up four pieces of paper from the floor. If Ned picked up three pieces, how many did they pick up total?

12) Debby had four sheets of paper in her desk and three more in her backpack. How many did she have total?

Answers

1. _____
2. _____
3. _____
4. _____
5. _____
6. _____
7. _____
8. _____
9. _____
10. _____
11. _____
12. _____

1-10	92	83	75	67	58	50	42	33	25	17
11-12	8	0								

Word Addition and Subtraction (within 10) Name: **Answer Key**

Solve each problem.

1) A grocery store had five bottles of regular soda and two bottles of diet soda. How many bottles did they have total? Add To (Result Unknown)

2) At the zoo Haley took six pictures. If her sister took another two pictures, how many did they take total? Add To (Result Unknown)

3) Maria received seven text messages before noon and another three after noon. How many text messages did Maria receive total? Add To (Result Unknown)

4) Amy had five pieces of candy. Her friend gave her three more pieces. How many pieces of candy did Amy have total? Add To (Result Unknown)

5) At the fair Olivia started with eight tickets and then bought two more. How many tickets did Olivia have total? Add To (Result Unknown)

6) An aquarium had seven fish in it. Later they added three fish. How many fish are in the aquarium now? Add To (Result Unknown)

7) On Facebook Katie had three photos of her friends and two photos of her family. How many photos did she have total? Add To (Result Unknown)

8) Sarah had five DS games and his friend had three games. How many do they have total? Add To (Result Unknown)

9) A clown gave away seven balloons to girls and two balloons to boys. How many balloons did he give away total? Add To (Result Unknown)

10) A farmer planted four seeds on Wednesday and another two seeds on Thursday. How many seeds did he plant total? Add To (Result Unknown)

11) Vanessa picked up four pieces of paper from the floor. If Ned picked up three pieces, how many did they pick up total? Add To (Result Unknown)

12) Debby had four sheets of paper in her desk and three more in her backpack. How many did she have total? Add To (Result Unknown)

Answers

1. 7
2. 8
3. 10
4. 8
5. 10
6. 10
7. 5
8. 8
9. 9
10. 6
11. 7
12. 7

1-10	92	83	75	67	58	50	42	33	25	17
11-12	8	0								

Word Addition and Subtraction (within 10)

Name:

Solve each problem.

10	10	6	8	10
8	9	5	8	7

1) A grocery store had five bottles of regular soda and two bottles of diet soda. How many bottles did they have total?

2) At the zoo Haley took six pictures. If her sister took another two pictures, how many did they take total?

3) Maria received seven text messages before noon and another three after noon. How many text messages did Maria receive total?

4) Amy had five pieces of candy. Her friend gave her three more pieces. How many pieces of candy did Amy have total?

5) At the fair Olivia started with eight tickets and then bought two more. How many tickets did Olivia have total?

6) An aquarium had seven fish in it. Later they added three fish. How many fish are in the aquarium now?

7) On Facebook Katie had three photos of her friends and two photos of her family. How many photos did she have total?

8) Sarah had five DS games and his friend had three games. How many do they have total?

9) A clown gave away seven balloons to girls and two balloons to boys. How many balloons did he give away total?

10) A farmer planted four seeds on Wednesday and another two seeds on Thursday. How many seeds did he plant total?

Answers

1. _____
2. _____
3. _____
4. _____
5. _____
6. _____
7. _____
8. _____
9. _____
10. _____

1-10	90	80	70	60	50	40	30	20	10	0

Word Addition and Subtraction (within 10)

Name:

Solve each problem.

1) Billy collected five cans to recycle on Monday and three more on Tuesday. How many cans did Billy collect all together?

2) A pet store had five birds that talked and four that didn't. How many birds did the pet store have total?

3) Paige received four text messages before noon and another three after noon. How many text messages did Paige receive total?

4) At the zoo Robin took eight pictures. If her sister took another two pictures, how many did they take total?

5) Isabel spent six minutes drawing at school and two minutes drawing at home. How many minutes total did she spend drawing?

6) A clown gave away four balloons to girls and three balloons to boys. How many balloons did he give away total?

7) While exercising Tom did five push-ups in the morning and four more in the afternoon. How many push-ups did Tom do total?

8) Edward had $5. Later he sold some of his old toys and got another $2. How much money does he have total?

9) For Halloween Dave got five ounces of candy and Olivia got three ounces of candy. What is the combined weight they received?

10) A farmer planted seven seeds on Wednesday and another two seeds on Thursday. How many seeds did he plant total?

11) A store sold six cold drinks and two hot drinks. How many drinks did they sell total?

12) Debby had two pieces of candy. Her friend gave her two more pieces. How many pieces of candy did Debby have total?

Answers

1. _____
2. _____
3. _____
4. _____
5. _____
6. _____
7. _____
8. _____
9. _____
10. _____
11. _____
12. _____

1-10	92	83	75	67	58	50	42	33	25	17
11-12	8	0								

Word Addition and Subtraction (within 10) Name: **Answer Key**

Solve each problem.

1) Billy collected five cans to recycle on Monday and three more on Tuesday. How many cans did Billy collect all together? — Add To (Result Unknown)

2) A pet store had five birds that talked and four that didn't. How many birds did the pet store have total? — Add To (Result Unknown)

3) Paige received four text messages before noon and another three after noon. How many text messages did Paige receive total? — Add To (Result Unknown)

4) At the zoo Robin took eight pictures. If her sister took another two pictures, how many did they take total? — Add To (Result Unknown)

5) Isabel spent six minutes drawing at school and two minutes drawing at home. How many minutes total did she spend drawing? — Add To (Result Unknown)

6) A clown gave away four balloons to girls and three balloons to boys. How many balloons did he give away total? — Add To (Result Unknown)

7) While exercising Tom did five push-ups in the morning and four more in the afternoon. How many push-ups did Tom do total? — Add To (Result Unknown)

8) Edward had $5. Later he sold some of his old toys and got another $2. How much money does he have total? — Add To (Result Unknown)

9) For Halloween Dave got five ounces of candy and Olivia got three ounces of candy. What is the combined weight they received? — Add To (Result Unknown)

10) A farmer planted seven seeds on Wednesday and another two seeds on Thursday. How many seeds did he plant total? — Add To (Result Unknown)

11) A store sold six cold drinks and two hot drinks. How many drinks did they sell total? — Add To (Result Unknown)

12) Debby had two pieces of candy. Her friend gave her two more pieces. How many pieces of candy did Debby have total? — Add To (Result Unknown)

Answers

1. 8
2. 9
3. 7
4. 10
5. 8
6. 7
7. 9
8. 7
9. 8
10. 9
11. 8
12. 4

1-10	92	83	75	67	58	50	42	33	25	17
11-12	8	0								

Word Addition and Subtraction (within 10)

Name:

Solve each problem.

7	9	8	7	8
8	9	7	10	9

1) Billy collected five cans to recycle on Monday and three more on Tuesday. How many cans did Billy collect all together?

2) A pet store had five birds that talked and four that didn't. How many birds did the pet store have total?

3) Paige received four text messages before noon and another three after noon. How many text messages did Paige receive total?

4) At the zoo Robin took eight pictures. If her sister took another two pictures, how many did they take total?

5) Isabel spent six minutes drawing at school and two minutes drawing at home. How many minutes total did she spend drawing?

6) A clown gave away four balloons to girls and three balloons to boys. How many balloons did he give away total?

7) While exercising Tom did five push-ups in the morning and four more in the afternoon. How many push-ups did Tom do total?

8) Edward had $5. Later he sold some of his old toys and got another $2. How much money does he have total?

9) For Halloween Dave got five ounces of candy and Olivia got three ounces of candy. What is the combined weight they received?

10) A farmer planted seven seeds on Wednesday and another two seeds on Thursday. How many seeds did he plant total?

Answers

1. _____
2. _____
3. _____
4. _____
5. _____
6. _____
7. _____
8. _____
9. _____
10. _____

1-10	90	80	70	60	50	40	30	20	10	0

Word Addition and Subtraction (within 10)

Name:

Solve each problem.

1) For Halloween Frank got seven ounces of candy and Vanessa got three ounces of candy. What is the combined weight they received?

2) A store has four shirts. Later they got in two more shirts. How many shirts does the store have now?

3) Janet had five DS games and his friend had two games. How many do they have total?

4) Bianca picked up eight pieces of paper from the floor. If John picked up two pieces, how many did they pick up total?

5) A store sold three cold drinks and two hot drinks. How many drinks did they sell total?

6) There were six people in line at lunch when four more got in line. How many people were there total in line?

7) Adam had six books. During the book fair he bought three more. How many books did Adam have total?

8) A grocery store had four bottles of regular soda and four bottles of diet soda. How many bottles did they have total?

9) At the fair Emily started with four tickets and then bought three more. How many tickets did Emily have total?

10) Gwen received four text messages before noon and another two after noon. How many text messages did Gwen receive total?

11) Sarah had four sheets of paper in her desk and three more in her backpack. How many did she have total?

12) A pet store had six birds that talked and two that didn't. How many birds did the pet store have total?

Answers

1. _____
2. _____
3. _____
4. _____
5. _____
6. _____
7. _____
8. _____
9. _____
10. _____
11. _____
12. _____

1-10	92	83	75	67	58	50	42	33	25	17
11-12	8	0								

Word Addition and Subtraction (within 10) Name: **Answer Key**

Solve each problem.

1) For Halloween Frank got seven ounces of candy and Vanessa got three ounces of candy. What is the combined weight they received? Add To (Result Unknown)

2) A store has four shirts. Later they got in two more shirts. How many shirts does the store have now? Add To (Result Unknown)

3) Janet had five DS games and his friend had two games. How many do they have total? Add To (Result Unknown)

4) Bianca picked up eight pieces of paper from the floor. If John picked up two pieces, how many did they pick up total? Add To (Result Unknown)

5) A store sold three cold drinks and two hot drinks. How many drinks did they sell total? Add To (Result Unknown)

6) There were six people in line at lunch when four more got in line. How many people were there total in line? Add To (Result Unknown)

7) Adam had six books. During the book fair he bought three more. How many books did Adam have total? Add To (Result Unknown)

8) A grocery store had four bottles of regular soda and four bottles of diet soda. How many bottles did they have total? Add To (Result Unknown)

9) At the fair Emily started with four tickets and then bought three more. How many tickets did Emily have total? Add To (Result Unknown)

10) Gwen received four text messages before noon and another two after noon. How many text messages did Gwen receive total? Add To (Result Unknown)

11) Sarah had four sheets of paper in her desk and three more in her backpack. How many did she have total? Add To (Result Unknown)

12) A pet store had six birds that talked and two that didn't. How many birds did the pet store have total? Add To (Result Unknown)

Answers

1. 10
2. 6
3. 7
4. 10
5. 5
6. 10
7. 9
8. 8
9. 7
10. 6
11. 7
12. 8

1-10	92	83	75	67	58	50	42	33	25	17
11-12	8	0								

Word Addition and Subtraction (within 10)

Name:

Solve each problem.

5	10	7	6	10
10	6	9	8	7

1) For Halloween Frank got seven ounces of candy and Vanessa got three ounces of candy. What is the combined weight they received?

2) A store has four shirts. Later they got in two more shirts. How many shirts does the store have now?

3) Janet had five DS games and his friend had two games. How many do they have total?

4) Bianca picked up eight pieces of paper from the floor. If John picked up two pieces, how many did they pick up total?

5) A store sold three cold drinks and two hot drinks. How many drinks did they sell total?

6) There were six people in line at lunch when four more got in line. How many people were there total in line?

7) Adam had six books. During the book fair he bought three more. How many books did Adam have total?

8) A grocery store had four bottles of regular soda and four bottles of diet soda. How many bottles did they have total?

9) At the fair Emily started with four tickets and then bought three more. How many tickets did Emily have total?

10) Gwen received four text messages before noon and another two after noon. How many text messages did Gwen receive total?

Answers

1. _____
2. _____
3. _____
4. _____
5. _____
6. _____
7. _____
8. _____
9. _____
10. _____

1-10	90	80	70	60	50	40	30	20	10	0